Name : _____

Quadrilaterals

Sheet 1

State whether each shape is a quadrilateral.

1)

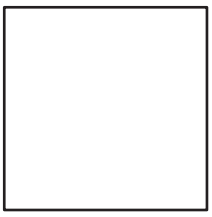

_____

2)

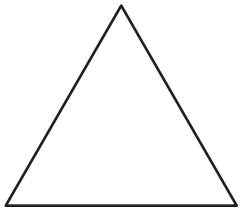

_____

3)

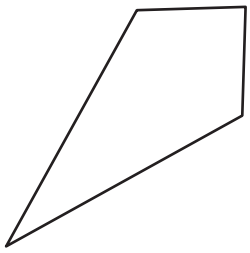

_____

4)

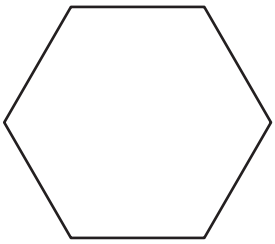

_____

5)

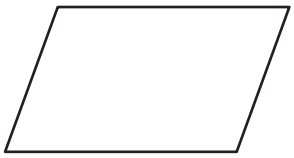

_____

6)

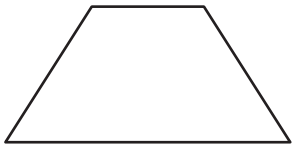

_____

7)

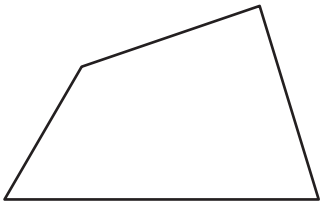

_____

8)

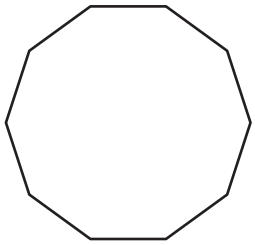

_____

9)

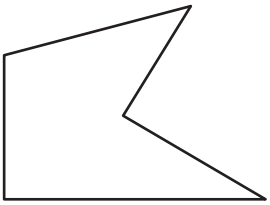

_____

10)

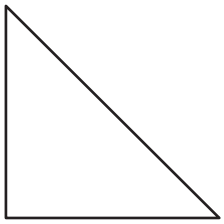

_____

11)

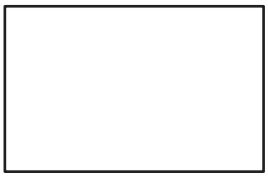

_____

12)

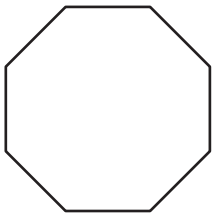

_____

Name : _____

Answer key

Quadrilaterals

Sheet 1

State whether each shape is a quadrilateral.

1)

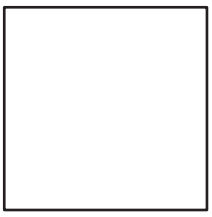

quadrilateral

2)

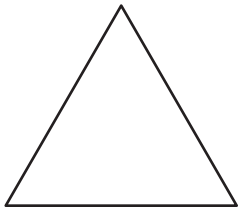

not a quadrilateral

3)

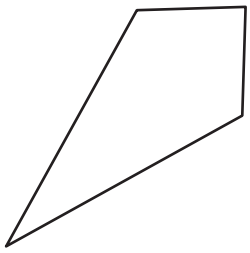

quadrilateral

4)

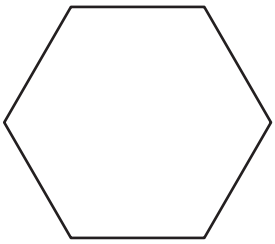

not a quadrilateral

5)

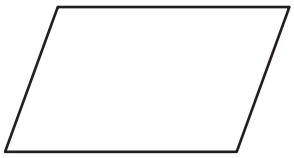

quadrilateral

6)

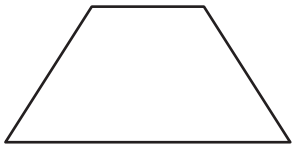

quadrilateral

7)

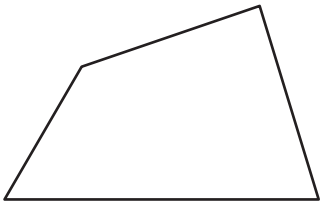

quadrilateral

8)

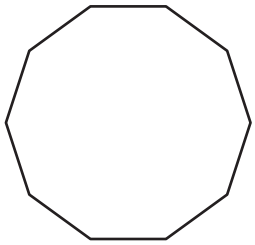

not a quadrilateral

9)

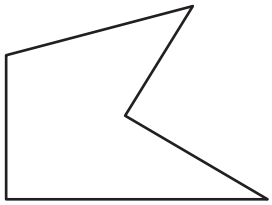

not a quadrilateral

10)

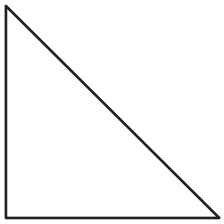

not a quadrilateral

11)

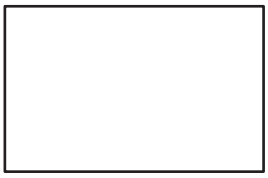

quadrilateral

12)

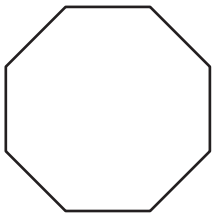

not a quadrilateral