Name:_____ Date:_____

Directions: Label the Shape with its correct name, number of Sides and number of vertices.

Shape Name	Sides	Vertices
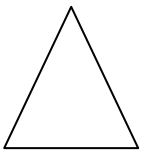 _____		
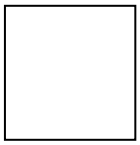 _____		
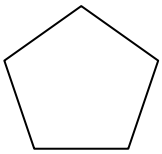 _____		
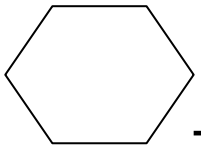 _____		
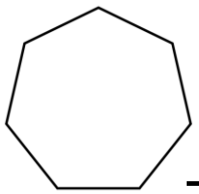 _____		
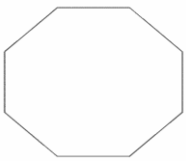 _____		
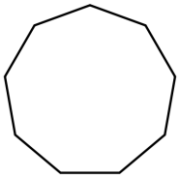 _____		
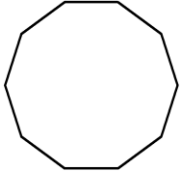 _____		

Name:_____ Date:_____

Directions: Label the shape with its correct name, number of sides and number of vertices.

Shape Name	Sides	Vertices
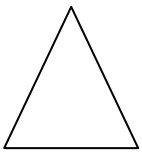 triangle	3	3
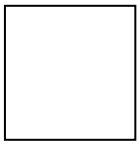 square	4	4
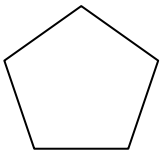 pentagon	5	5
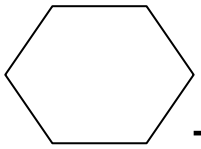 hexagon	6	6
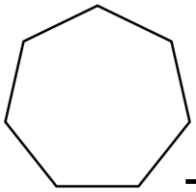 heptagon	7	7
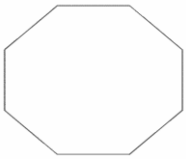 octagon	8	8
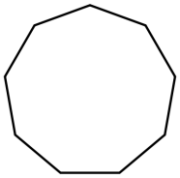 nonagon	9	9
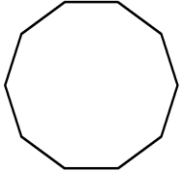 decagon	10	10